Name _____ Class Period _____ Score _____/5

Proportional and Nonproportional Relationships in Graphs

On the graphs below, plot the values from the five tables on the Identifying Proportional and Nonproportional Relationships worksheet. Make sure to label the x-axis and the y-axis. Write appropriate numbers for the scale on the y – axes.

1.

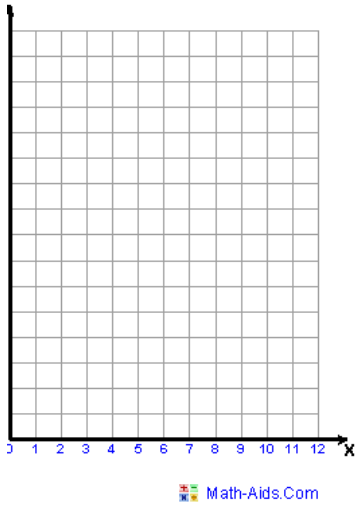

2.

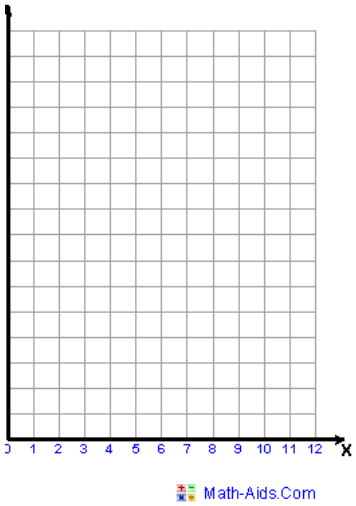

3.

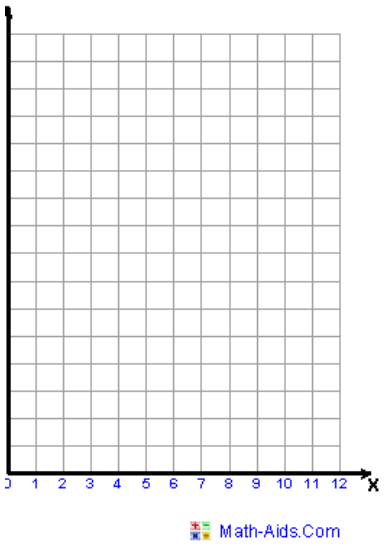

4a)

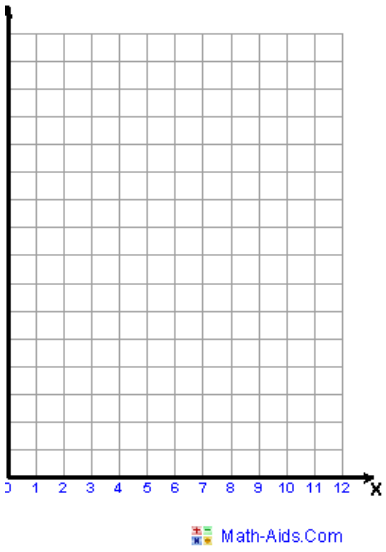

4b)

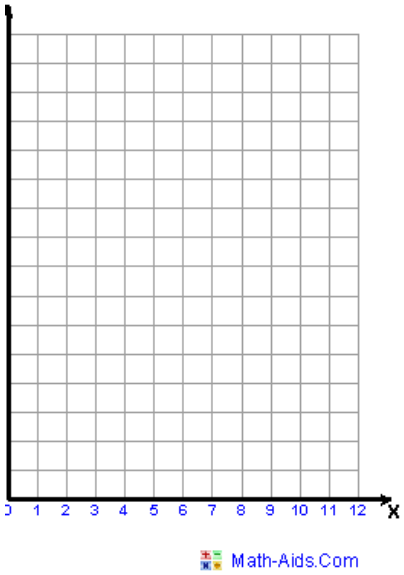

4c)

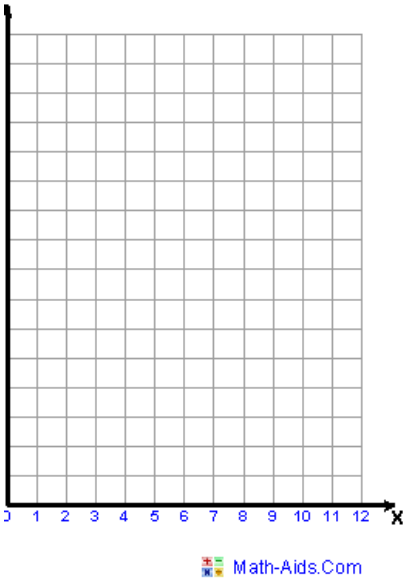

5.

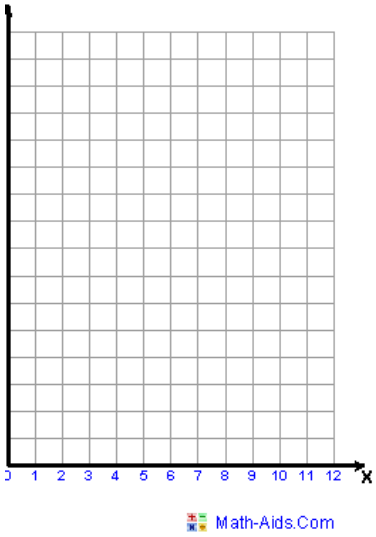

Now that you have graphed all of the tables from the worksheet, answer the following questions. Compare the look of each graph to all of the other graphs.

Do you see any similarities in the graphs? What do you see that's different in the graphs?

_____

_____

_____

_____